पु॰ना International School

Shree Swaminarayan Gurukul, Zundal

Jr.Kg

Mathmatics

Summer Homework

2023-24

Curved Lines Worksheet

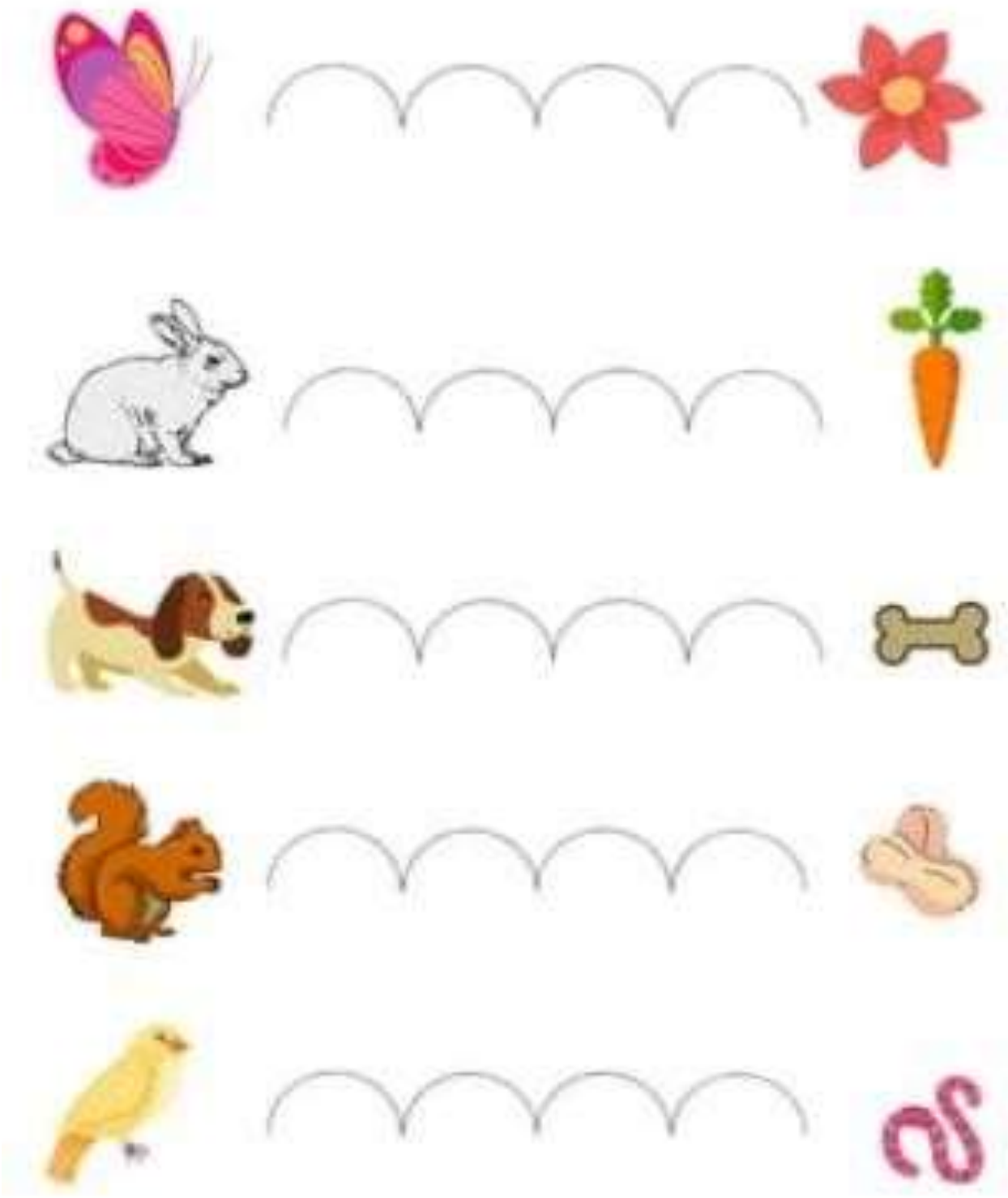

Circle the picture that is different.

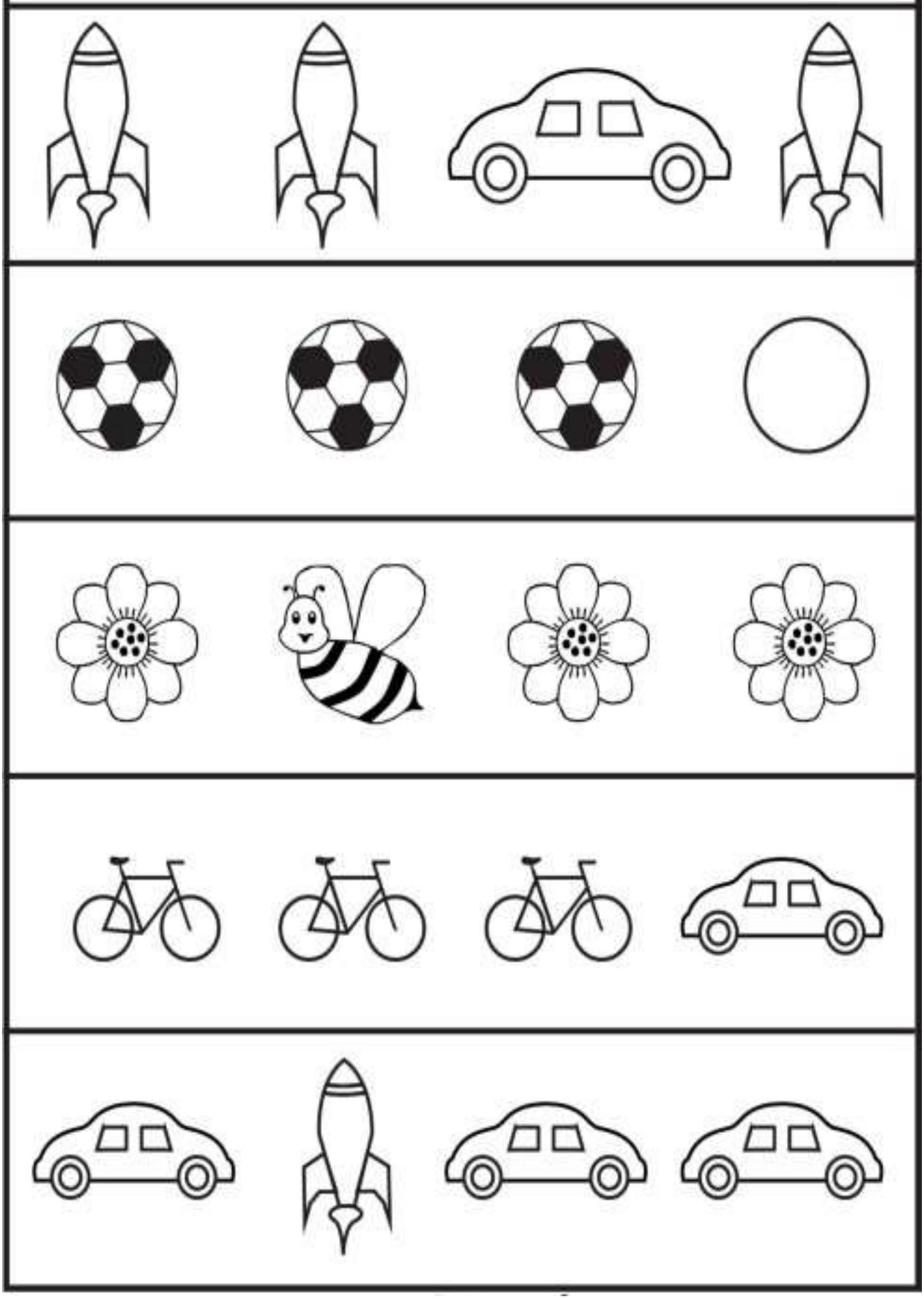

Tall or Short?

Look at the pictures and answer the questions. Name _____

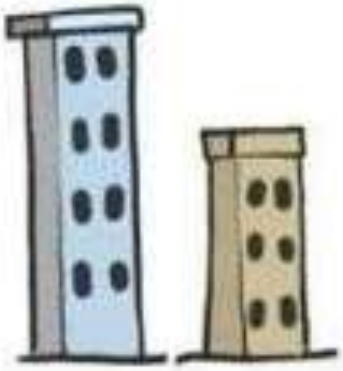

Which building is taller? Circle it.

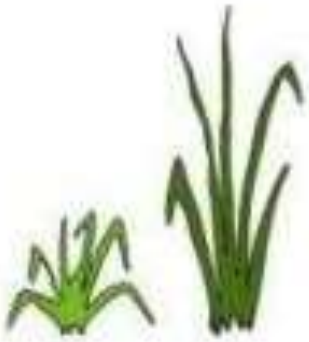

Which grass is shorter? Circle it.

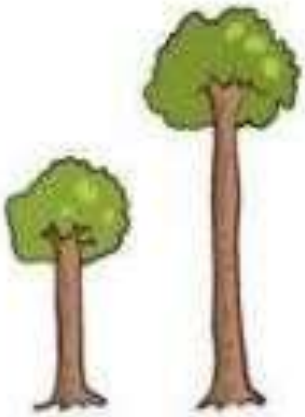

Which tree is taller? Circle it.

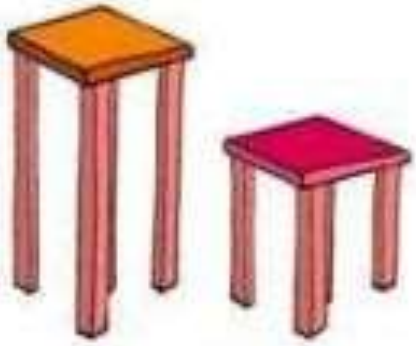

Which table is shorter? Circle it.

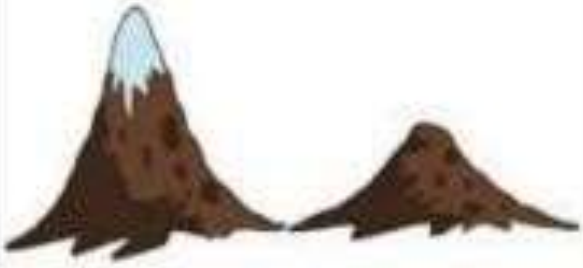

Which mountain is taller? Circle it.

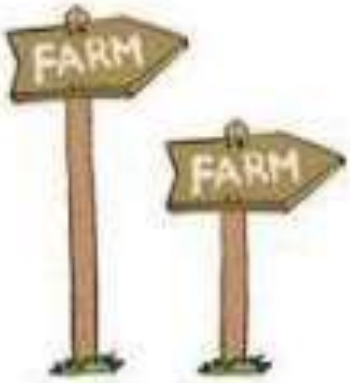

Which house is shorter? Circle it.

Evaluation

Direction: Color the shapes then match them correctly.

1. 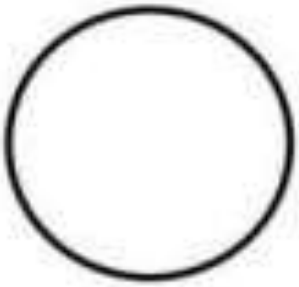

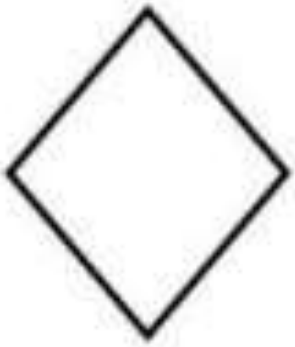

2. 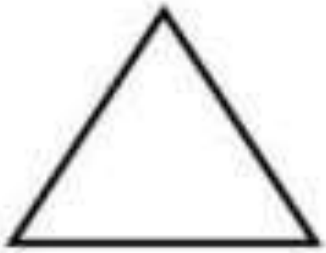

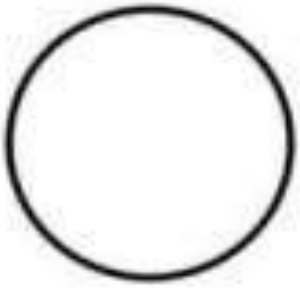

3. 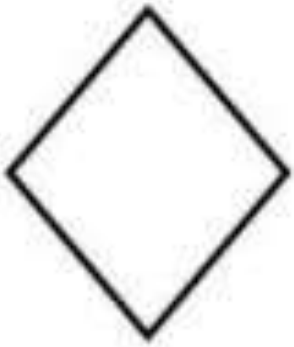

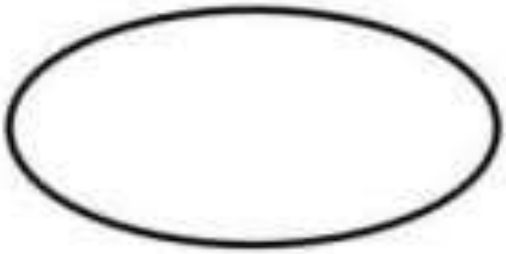

4. 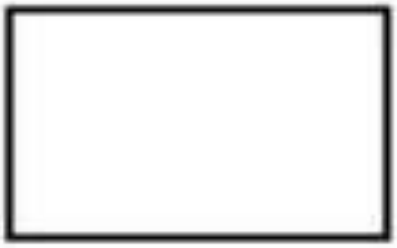

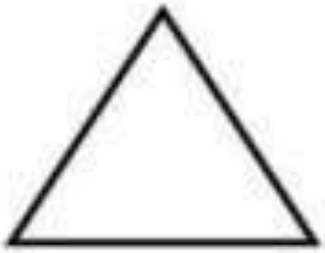

5. 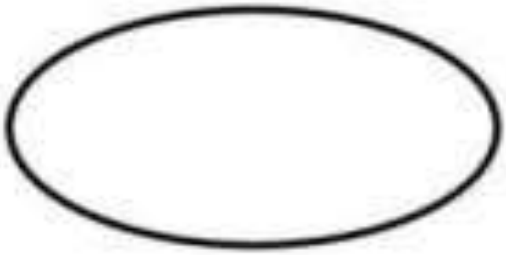

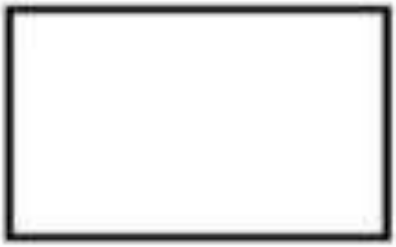